Gemeinsam Zählen

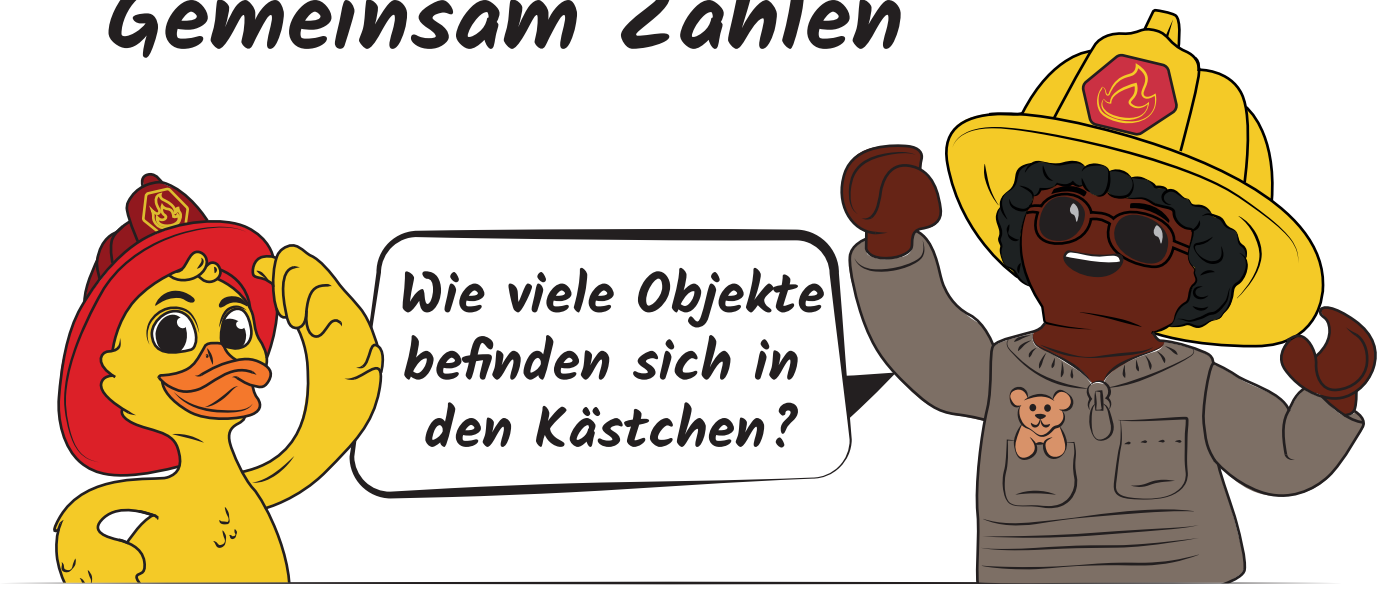

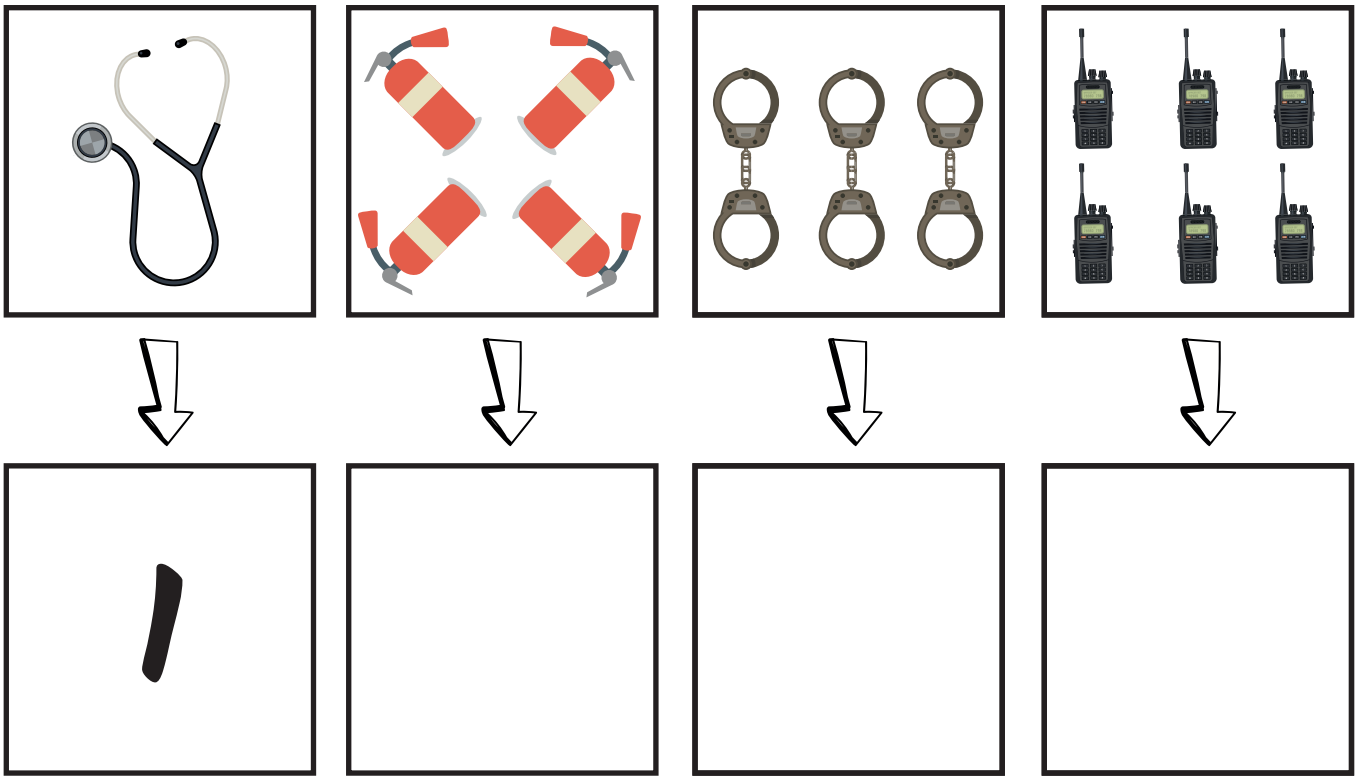

playmobil®

Schwungübungen

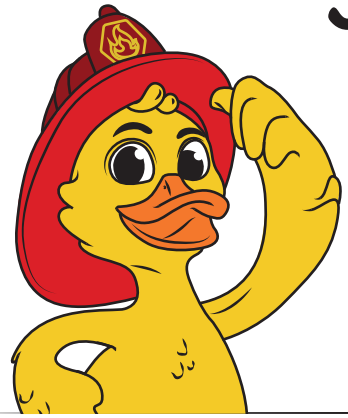

Zeichne die Linien nach.

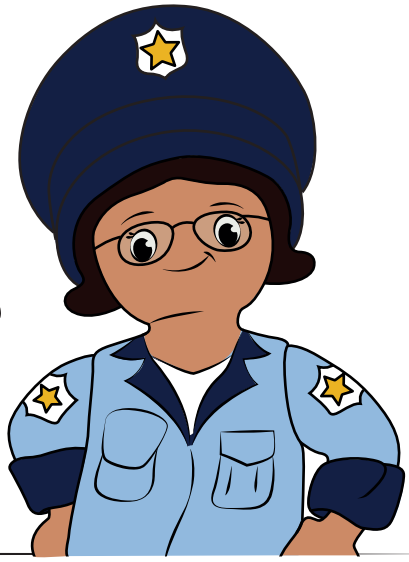

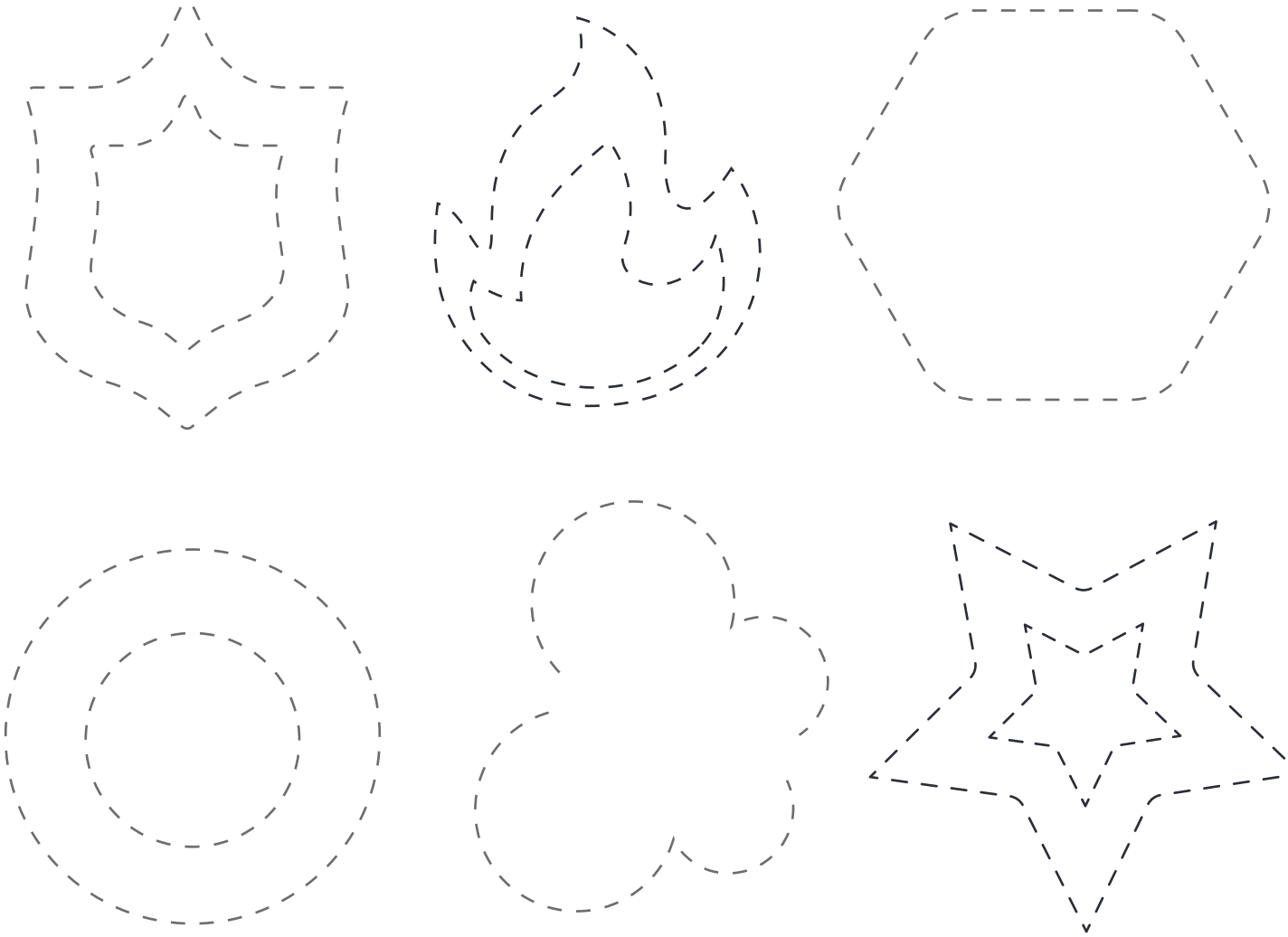

playmobil®